Centre Number	Candidate Number	Name

CAMBRIDGE INTERNATIONAL EXAMINATIONS
International General Certificate of Secondary Education

GEOGRAPHY **0460/01**

Paper 1

October/November 2003

1 hour 45 minutes

INSERT 1

READ THESE INSTRUCTIONS FIRST

This insert contains Fig. 1 and Table 1 for Question 1.

If you have answered Question 1, write your name, Centre number and candidate number in the spaces at the top of this page and attach the insert to your answer paper/answer booklet.

This document consists of **2** printed pages.

MML 3328 5/02 S40494/1
© CIE 2003

UNIVERSITY *of* CAMBRIDGE
Local Examinations Syndicate

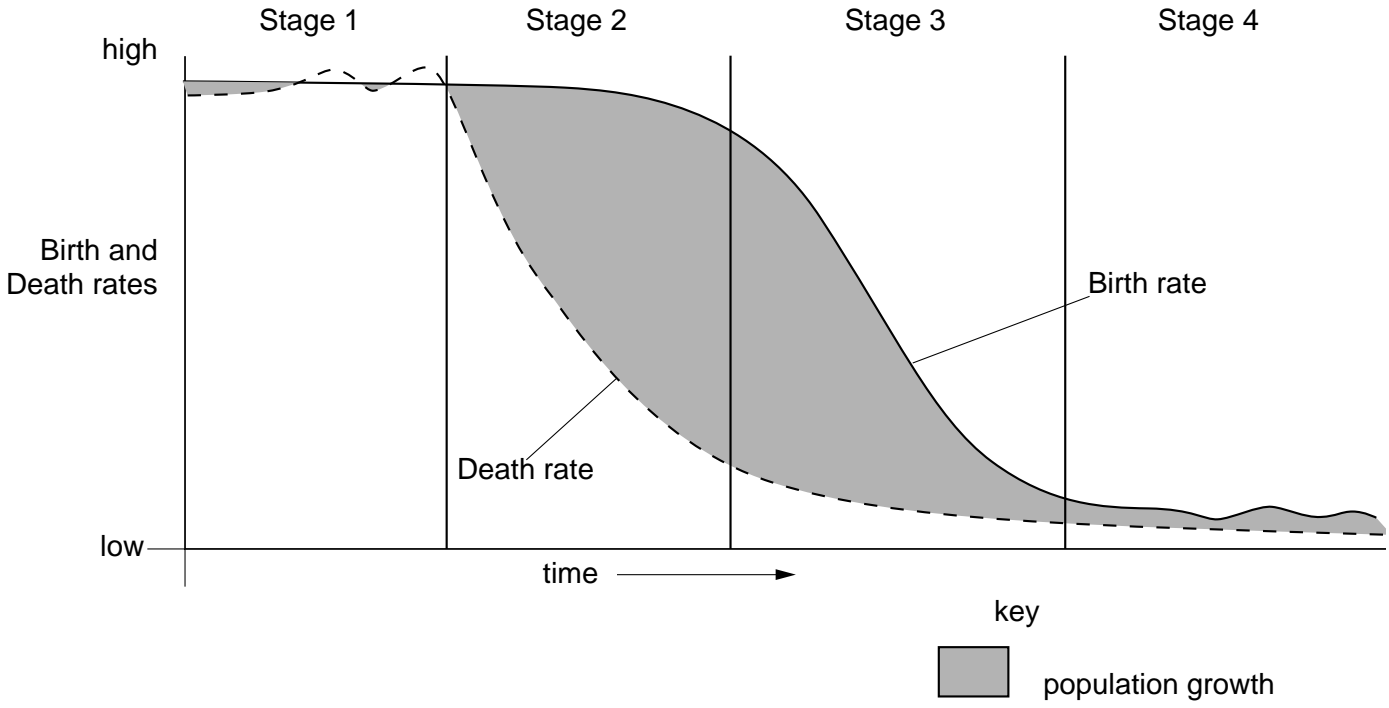

Fig. 1 for Question 1

Stages of population change through time

Table 1 for Question 1

Stage 1	Stage 2	Stage 3	Stage 4
high birth rate …… and …… death rate	high birth rate …… death rate	falling birth rate …… death rate	…… and …… birth rate low death rate

CAMBRIDGE INTERNATIONAL EXAMINATIONS
International General Certificate of Secondary Education

GEOGRAPHY **0460/01**

Paper 1

October/November 2003

1 hour 45 minutes

INSERT 2

READ THESE INSTRUCTIONS FIRST

This insert contains Photograph A for Question 2 and Fig. 11 for Question 6.

This document consists of **3** printed pages and **1** blank page.

MML 3328 5/02 S40494/1
© CIE 2003

UNIVERSITY *of* CAMBRIDGE
Local Examinations Syndicate

Photograph A for Question 2

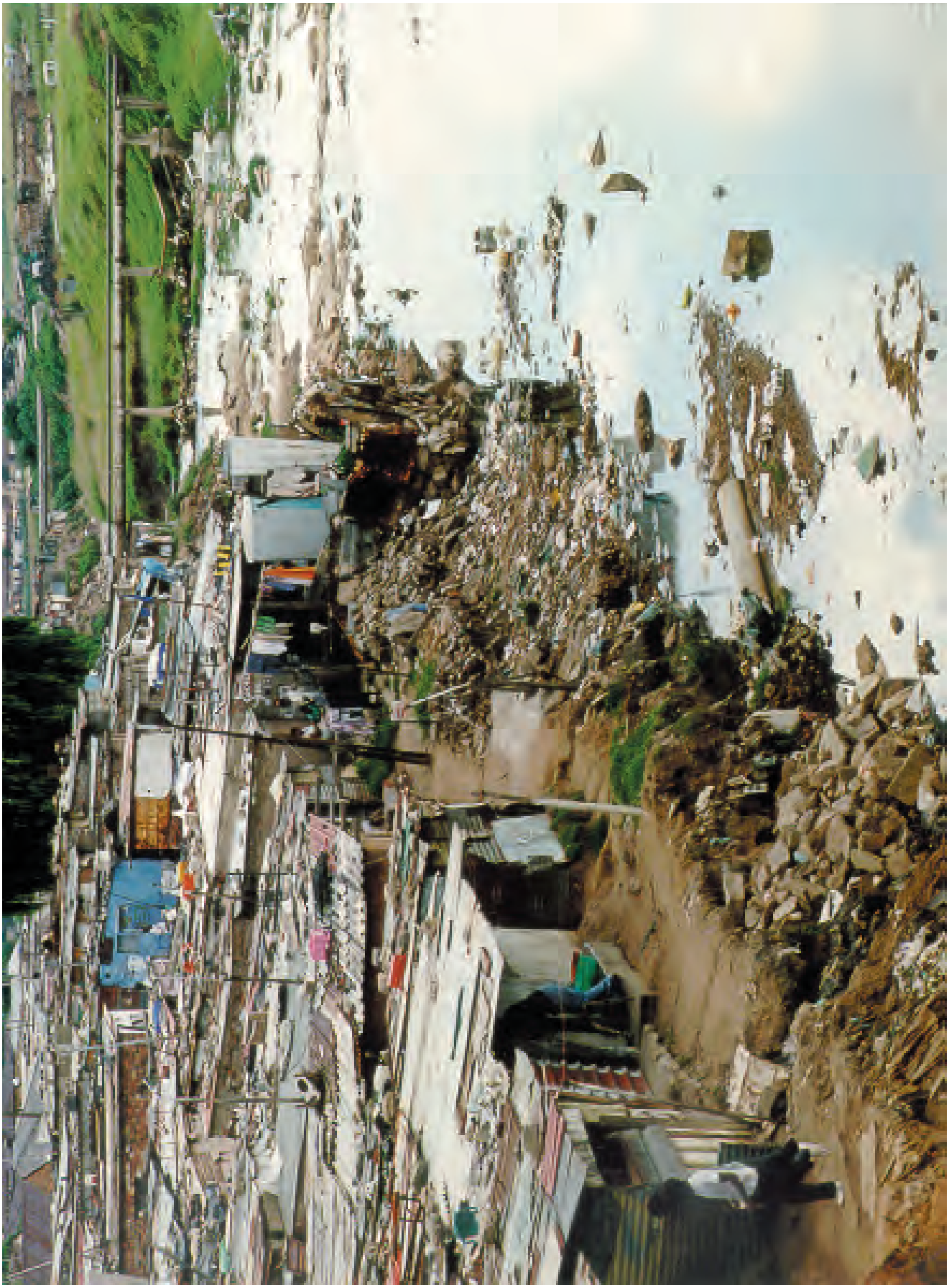

Fig. 11 for Question 6

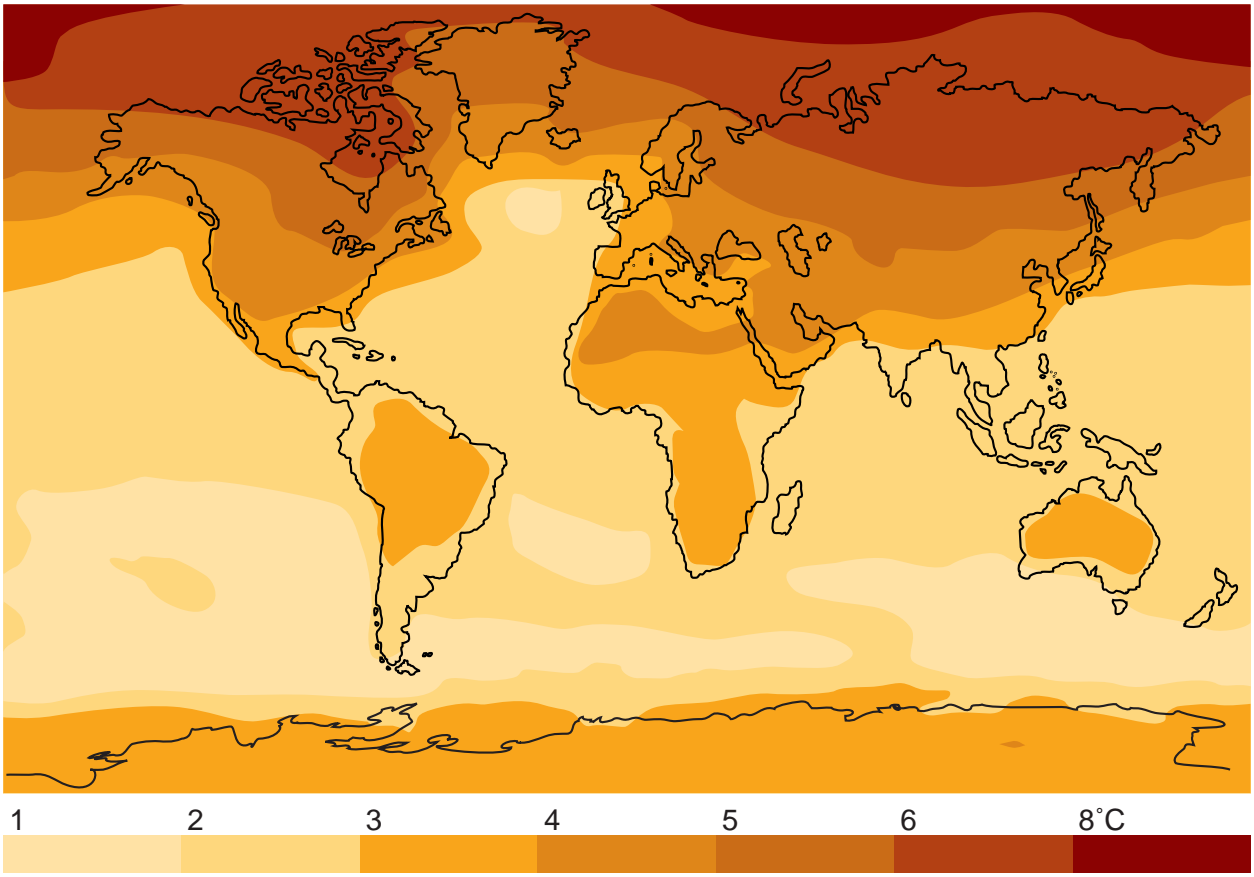

The annual mean change of the temperature between now and 2100 if the world does not act on warnings. Some areas could be 8˚C hotter

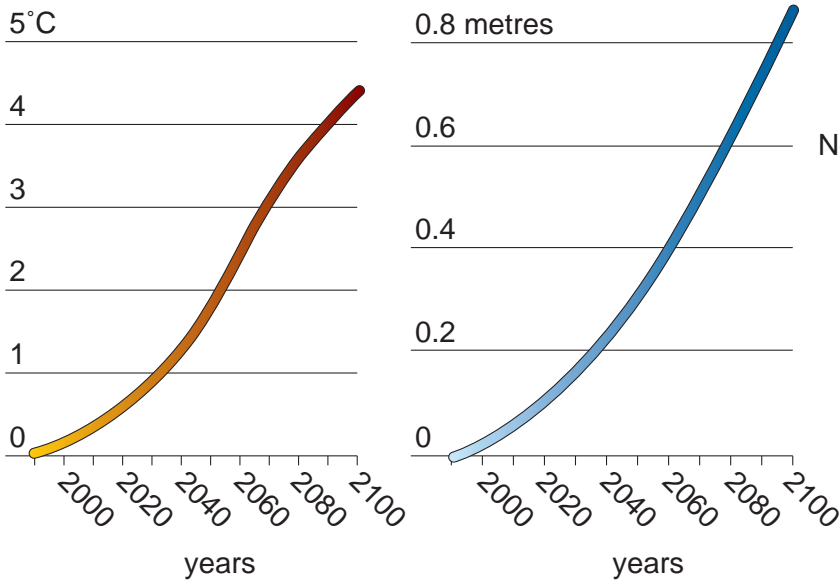

Temperature change and sea level rise
without political action to cut emissions

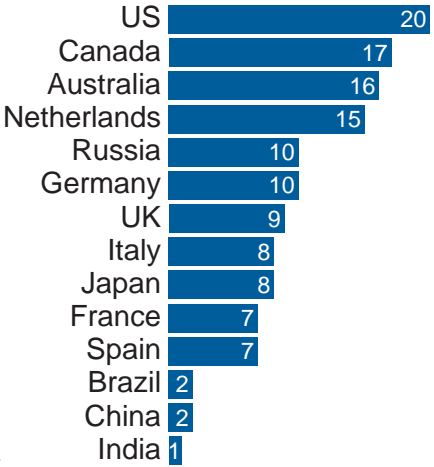

CO_2 emissions
tonnes CO_2 emissions from fossil fuel combustion, per capita, 1998

BLANK PAGE